Combined Graduate Level Examination 2021 Tier - I

Roll Number	
Candidate Name	Dots Academy
Venue Name	
Exam Date	13/04/2022
Exam Time	4:00 PM - 5:00 PM
Subject	CGLE 2021 Tier I

Section : **General Intelligence and Reasoning**

Q.1 Select the letter-cluster from among the given options that can replace the question mark (?) in the following series.

DJRZ, HDZP, LXHF, PRPV, ?

Ans
✗ 1. TMXK
✗ 2. ULYL
✗ 3. TLXM
✓ 4. TLXL

Dots Academy

Question ID : **65497843070**
Status : **Answered**
Chosen Option : **4**

Q.2 Select the number from among the given options that can replace the question mark (?) in the following series.

240, 120, ?, 180, 360, 900

Ans
✗ 1. 150
✗ 2. 148
✓ 3. 120
✗ 4. 130

Question ID : **65497843082**
Status : **Not Attempted and Marked For Review**
Chosen Option : **--**

Q.3 Select the number from among the given options that can replace the question mark (?) in the following series.

7, 11, 14, 25, 29, 55, ?

Ans
✗ 1. 90
✓ 2. 60
✗ 3. 59
✗ 4. 95

Question ID : **65497844293**
Status : **Answered**
Chosen Option : **3**

Q.4 **Five friends, Vishnu, Chirag, Raina, Kavya and Surbhi, are sitting around a circular table, facing the centre. Vishnu is to the immediate right of Kavya. Chirag is third to the left of Kavya. Surbhi is not adjacent to Chirag. Who is second to the left of Kavya?**

Ans

✗ 1. Chirag

✓ 2. Raina

✗ 3. Vishnu

✗ 4. Surbhi

Question ID : **65497843483**
Status : **Answered**
Chosen Option : **2**

Q.5 **If the numbers 15 and 21 are interchanged, then which of the following equations will be correctly balanced?**

Ans

✗ 1. 26 + 21 × 15 ÷ 3 − 14 = 108

✓ 2. 63 ÷ 15 + 21 × 5 − 4 = 74

✗ 3. 62 ÷ 31 − 21 + 15 × 3 = 80

✗ 4. 24 − 21 ÷ 3 + 15 − 7 = 23

Dots Academy

Question ID : **65497843087**
Status : **Answered**
Chosen Option : **2**

Q.6

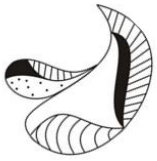

Which of the option figures when rotated 180° clockwise and then 45° anticlockwise will result in the given question figure?

Ans

✔ 1.

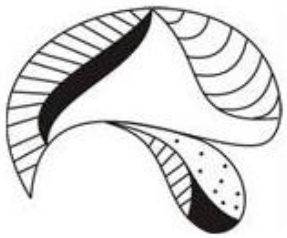

✘ 2.

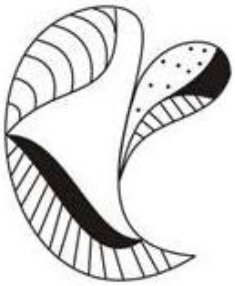

✘ 3.

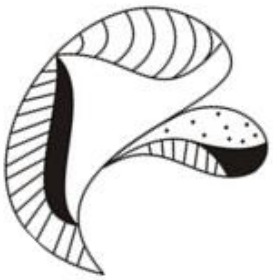

✘ 4.

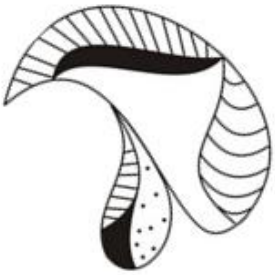

Dots Academy

Question ID : **65497842684**
Status : **Answered**
Chosen Option : **3**

Q.7 Select the correct water image of the given combination of numbers.

8 9 6 5 4 2 3

Ans

✗ 1. 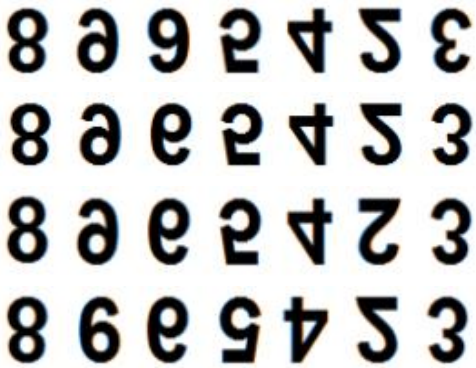

✓ 2.

✗ 3.

✗ 4.

Dots Academy

Question ID : **65497843496**
Status : **Answered**
Chosen Option : **2**

Q.8 **Select the number that can replace the question mark (?) in the given table.**

5 16 77
8 19 149
13 12 ?

Ans

✗ 1. 151

✗ 2. 157

✓ 3. 153

✗ 4. 155

Question ID : **65497844297**
Status : **Not Attempted and Marked For Review**
Chosen Option : **--**

Q.9 Select the Venn diagram that best represents the relationship between the following.

Human, Teacher, Clerk, Peon

Ans

✗ 1.

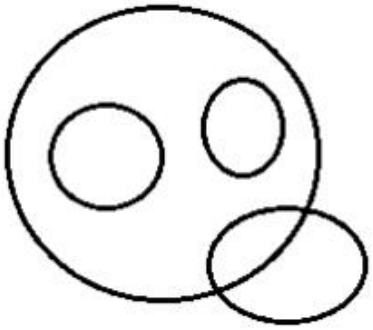

✗ 2.

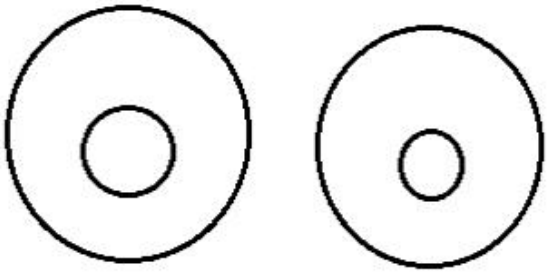

✗ 3.

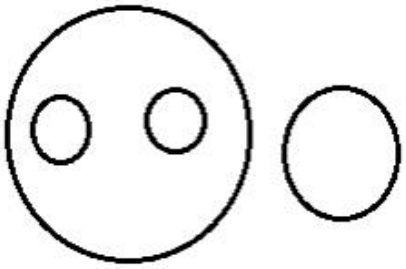

✓ 4.

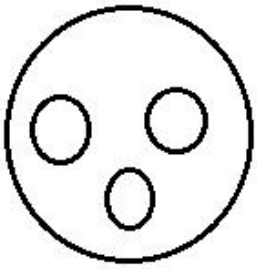

Dots Academy

Question ID : **65497842892**
Status : **Answered**
Chosen Option : **4**

Q.10 Select the correct combination of mathematical signs that can sequentially replace the * signs and balance the given equation.

34 * 17 * 54 * 18 * 6 * 56

Ans
✔ 1. ÷, −, +, ×, =
✘ 2. ÷, −, ×, +, =
✘ 3. ×, +, ÷, −, =
✘ 4. +, ÷, ×, −, =

Dots Academy

Question ID : **65497843490**
Status : **Answered**
Chosen Option : **1**

Q.11 If Arpita is the only daughter of Pritam's wife's mother's husband, then how is Arpita related to Pritam's son?

Ans
✔ 1. Mother
✘ 2. Paternal granddaughter
✘ 3. Daughter
✘ 4. Sister

Question ID : **65497843482**
Status : **Answered**
Chosen Option : **1**

Q.12 The average score (runs/match) of Mithali before the start of the women's national series was 45. In the women's national series of 10 matches, her total score was 500 runs. Find the total number of matches played by her till date, if her new average after the series is 47.5.

Ans
✘ 1. 38
✘ 2. 28
✔ 3. 20
✘ 4. 30

Question ID : **65497842882**
Status : **Not Attempted and Marked For Review**
Chosen Option : **--**

Q.13 Select the combination of letters that when sequentially placed in the blanks of the given series will complete the series.

Q _ T _ S _ K _ R _ _ K _ R S

Ans
✔ 1. K R Q T S Q T
✘ 2. K R T R S Q T
✘ 3. K R Q T S K T
✘ 4. K R Q T S Q R

Question ID : **65497843683**
Status : **Answered**
Chosen Option : **1**

Q.14 **Four letter-clusters have been given, out of which three are alike in some manner and one is different. Select the letter-cluster that is different.**

Ans

✗ 1. LRPV

✓ 2. CNDV

✗ 3. SYGM

✗ 4. DBJH

Question ID : **65497844284**
Status : **Answered**
Chosen Option : **1**

Q.15 **In a certain code language, LOOK is coded as 2330 and BALL is coded as 1413. How will HELP be coded in that language?**

Ans

✓ 1. 2417

✗ 2. 2420

✗ 3. 3461

✗ 4. 2415

Dots Academy

Question ID : **65497842671**
Status : **Not Attempted and Marked For Review**
Chosen Option : **--**

Q.16 **In a certain code language, 'MANIA' is written as 'NZOHZ' and 'PROUD' is written as 'QSNTE'. How will 'DONKEY' be written in that language?**

Ans

✗ 1. EPOLFZ

✗ 2. CNONDZ

✗ 3. ENPLDX

✓ 4. ENOLDZ

Question ID : **65497843680**
Status : **Not Attempted and Marked For Review**
Chosen Option : **--**

Q.17

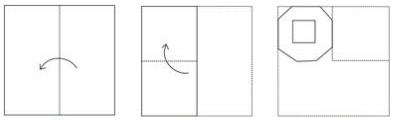

The sequence of folding a piece of paper (figures i and ii) and the manner in which the folded paper has been cut (figure iii) is shown in the following figures. Select the option that would most closely resemble the unfolded form of figure (iii).

(i) (ii) (iii)

Ans

✗ 1. 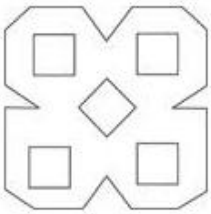

✗ 2. 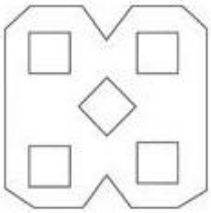

✓ 3. 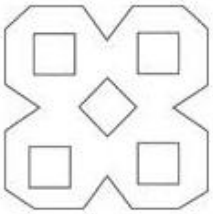

✗ 4. 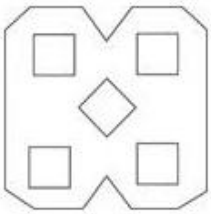

Dots Academy

Question ID : **65497842689**
Status : **Answered**
Chosen Option : **3**

Q.18 Select the correct option that indicates the arrangement of the given words in a logical and meaningful order.

1. Displaying
2. Sketching
3. Colouring
4. Framing

Ans

✗ 1. 3, 4, 2, 1

✗ 2. 2, 1, 4, 3

✓ 3. 2, 3, 4, 1

✗ 4. 4, 3, 1, 2

Question ID : **65497843475**
Status : **Answered**
Chosen Option : **3**

Q.19 **Select the option that is related to the third letter-cluster in the same way as the second letter-cluster is related to the first letter cluster.**

KCH : GXS :: TJD : ?

Ans
✔ 1. PQW
✘ 2. PNH
✘ 3. QNW
✘ 4. QMX

Dots Academy

Question ID : **65497842871**
Status : **Answered**
Chosen Option : **2**

Q.20 **Select the option that is related to the third number in the same way as the second number is related to the first number.**

7 : 56 :: 11 : ?

Ans
✘ 1. 98
✔ 2. 132
✘ 3. 77
✘ 4. 101

Question ID : **65497842679**
Status : **Not Answered**
Chosen Option : **--**

Q.21

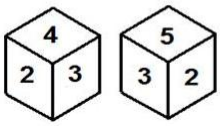

Two different positions of the same dice are shown, the six faces of which are numbered from 1 to 6. Select the number that will be on the face opposite to the one having 4.

Ans
✘ 1. 6
✔ 2. 5
✘ 3. 1
✘ 4. 2

Question ID : **65497843090**
Status : **Answered**
Chosen Option : **4**

Q.22

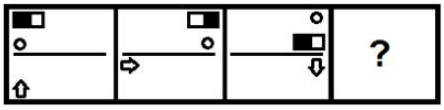

Select the figure from among the given options that can replace the question mark (?) in the following series.

Ans

✔ 1.

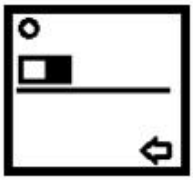

✘ 2.

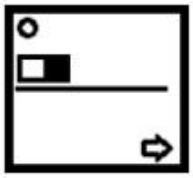

✘ 3.

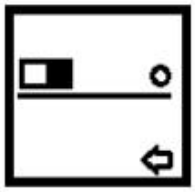

✘ 4.

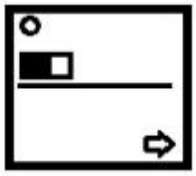

Dots Academy

Question ID : **65497843493**
Status : **Answered**
Chosen Option : **1**

Q.23

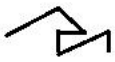

Select the option figure in which the given figure is embedded (rotation is NOT allowed).

Ans

✗ 1. 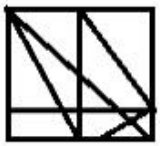

✗ 2. 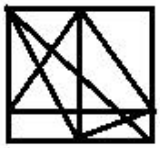

✗ 3. 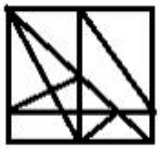

✓ 4. 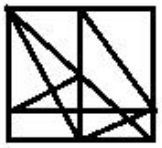

Dots Academy

Question ID : **65497844303**
Status : **Answered**
Chosen Option : **3**

Q.24 **In a certain code language,**
'cool drinks available here' is written as 'bhu man juk lop',
'available lost objects here' is written as 'gan bhu nut juk',
'be cool search objects' is written as 'vax der man nut', and
'available drinks desert search' is written as 'but juk der lop'.
How will 'lost drinks' be written in that language?

Ans

✗ 1. juk gan

✓ 2. gan lop

✗ 3. nut gan

✗ 4. lop bhu

Question ID : **65497844288**
Status : **Not Attempted and Marked For Review**
Chosen Option : **--**

Q.25 **Read the given statements and conclusions carefully. Assuming that the information given in the statements is true, even if it appears to be at variance with commonly known facts, decide which of the given conclusions logically follow(s) from the statements.**

Statements:
No police officer is a doctor.
Some doctors are specialists.
All engineers are doctors.

Conclusions:
I. Some engineers are police officers.
II. No engineer is a police officer.
III. Some doctors are engineers.

Dots Academy

Ans
✗ 1. Either conclusion I or II and III follow(s).
✓ 2. Only conclusions II and III follow.
✗ 3. Only conclusions I and II follow.
✗ 4. Only conclusion II follows.

Question ID : **65497843080**
Status : **Answered**
Chosen Option : **4**

Section : **General Awareness**

Q.1 **Fouaad Mirza is an Indian _____**

Ans
✗ 1. boxer
✗ 2. golfer
✓ 3. equestrian
✗ 4. cricketer

Question ID : **65497842917**
Status : **Answered**
Chosen Option : **2**

Q.2 **A typical adult human body contains about _____ of magnesium.**

Ans
✗ 1. 10 g
✗ 2. 20 g
✓ 3. 25 g
✗ 4. 15 g

Question ID : **65497842903**
Status : **Answered**
Chosen Option : **4**

Q.3 **In which of the following years did the Ramsar convention to promote conservation and wise use of all wetlands through regional actions and international cooperation come to force in India?**

Ans
- ✗ 1. 1990
- ✗ 2. 1980
- ✗ 3. 1989
- ✓ 4. 1982

Question ID : **65497842901**
Status : **Not Attempted and Marked For Review**
Chosen Option : **--**

Q.4 **In which of the following Indian states will you find the Tibetan Buddhist Golden Temple?**

Ans
- ✗ 1. Himachal Pradesh
- ✓ 2. Karnataka
- ✗ 3. Sikkim
- ✗ 4. Tamil Nadu

Question ID : **65497843096**
Status : **Answered**
Chosen Option : **1**

Q.5 **In which of the following Indian states is the Gorichen peak located?**

Ans
- ✗ 1. Madhya Pradesh
- ✗ 2. Nagaland
- ✓ 3. Arunachal Pradesh
- ✗ 4. Himachal Pradesh

Dots Academy

Question ID : **65497843107**
Status : **Answered**
Chosen Option : **1**

Q.6 **Who among the following was selected for the inaugural Chhattisgarh Veerni Award in April 2021?**

Ans
- ✗ 1. Trimbak Sharma
- ✗ 2. Teejan Bai
- ✗ 3. Kishore Sahu
- ✓ 4. Dutee Chand

Question ID : **65497842912**
Status : **Not Attempted and Marked For Review**
Chosen Option : **--**

Q.7 **Which of the following is NOT a percussion instrument?**

Ans
✗ 1. Ghatam
✓ 2. Sarod
✗ 3. Tabla
✗ 4. Mridangam

Dots Academy

Question ID : **65497844307**
Status : **Answered**
Chosen Option : **2**

Q.8 **South Asian leaders signed the SAARC Charter at the first summit in _____ in the year 1985.**

Ans
✓ 1. Dhaka
✗ 2. Delhi
✗ 3. Colombo
✗ 4. Thimphu

Question ID : **65497844329**
Status : **Not Attempted and Marked For Review**
Chosen Option : **--**

Q.9 **Who among the following is the author of the book 'Myth = Mithya : Decoding Hindu Mythology'?**

Ans
✗ 1. Shashi Tharoor
✗ 2. Vikram Seth
✗ 3. Amitav Ghosh
✓ 4. Devdutt Pattanaik

Question ID : **65497842709**
Status : **Not Attempted and Marked For Review**
Chosen Option : **--**

Q.10 **Which of the following is commonly referred to as 'Ozone Hole'?**

Ans
✗ 1. Lithosphere
✗ 2. Troposphere
✗ 3. Biosphere
✓ 4. Stratosphere

Question ID : **65497843508**
Status : **Answered**
Chosen Option : **4**

Q.11 During the rule of which dynasty were Nalanda and Vikramashila universities founded?

Ans
1. The Pratihara
2. The Senas
3. The Palas
4. The Rashtrakutas

Question ID : **65497843110**
Status : **Not Attempted and Marked For Review**
Chosen Option : **--**

Q.12 In which year was the Immunization Programme introduced in India as 'Expanded Programme of Immunization' (EPI) by the Ministry of Health and Family Welfare?

Ans
1. 1980
2. 1982
3. 1978
4. 1974

Dots Academy

Question ID : **65497844313**
Status : **Not Attempted and Marked For Review**
Chosen Option : **--**

Q.13 In which of the following years was the Citizenship Act passed for the first time in India?

Ans
1. 1959
2. 1962
3. 1947
4. 1955

Question ID : **65497843520**
Status : **Answered**
Chosen Option : **4**

Q.14 Which of the following mountains is located near the river Dhauliganga?

Ans
1. Anamudi
2. Hathi Parvat
3. Kamet
4. Nanda Devi

Question ID : **65497844320**
Status : **Answered**
Chosen Option : **1**

Q.15 Which of the following two teams played against each other in the first match of IPL 2021?

Ans
1. Punjab Kings and Delhi Capitals
2. Mumbai Indians and Royal Challengers Bangalore
3. Kolkata Knight Riders and Rajasthan Royals
4. Chennai Super Kings and Sunrisers Hyderabad

Question ID : **65497843118**
Status : **Answered**
Chosen Option : **4**

Q.16 According to the Output Method, GDP is calculated as:

Dots Academy

Ans
1. GDP at Constant Prices – Taxes + Subsidies
2. GDP at Constant Prices – Taxes
3. GDP at Constant Prices + Subsidies
4. GDP at Constant Prices + Taxes – Subsidies

Question ID : **65497843503**
Status : **Answered**
Chosen Option : **1**

Q.17 On 21 October 1943, Subhash Chandra Bose proclaimed the formation of the Provisional Government of Free India in _____.

Ans
1. Japan
2. Germany
3. Russia
4. Singapore

Question ID : **65497842707**
Status : **Answered**
Chosen Option : **3**

Q.18 The Mesopotamians wrote on tablets made of:

Ans
1. limestone
2. slate
3. sandstone
4. clay

Question ID : **65497844321**
Status : **Answered**
Chosen Option : **4**

Q.19 **Which amendment to the Constitution of India changed the description of India from a 'sovereign democratic republic' to a 'sovereign, socialist secular democratic republic' and also changed the words 'unity of the nation' to 'unity and integrity of the nation'?**

Ans
- ✔ 1. 42nd
- ✘ 2. 47th
- ✘ 3. 40th
- ✘ 4. 44th

Question ID : **65497842711**
Status : **Answered**
Chosen Option : **1**

Q.20 **With which bank have Dena Bank and Vijaya Bank been merged?**

Ans
- ✘ 1. United Bank of India
- ✘ 2. Corporation Bank
- ✘ 3. Punjab National Bank
- ✔ 4. Bank of Baroda

Dots Academy

Question ID : **65497842693**
Status : **Answered**
Chosen Option : **4**

Q.21 **Which of the following is correctly paired?**

Ans
- ✘ 1. Bromide ion - F^-
- ✘ 2. Fluoride ion - Cl^-
- ✘ 3. Ammonia - OH^-
- ✔ 4. Cyanide ion - CN^-

Question ID : **65497843100**
Status : **Answered**
Chosen Option : **4**

Q.22 **As per the Census of 2011, which of the following states/UT has literacy rate of more than 90%?**

Ans
- ✘ 1. Goa
- ✔ 2. Mizoram
- ✘ 3. Tripura
- ✘ 4. Rajasthan

Question ID : **65497843510**
Status : **Answered**
Chosen Option : **4**

Q.23 **The _____ Scheme, which is an initiative of the Ministry of Drinking Water and Sanitation, seeks to provide water to 115 Indian districts to help them in meeting their basic needs such as drinking, cooking and other domestic essentials.**

Ans
✔ 1. SWAJAL
✘ 2. NIRMAL
✘ 3. NEER
✘ 4. PRAJWAL

Question ID : **65497842698**
Status : **Answered**
Chosen Option : **3**

Q.24 **For Rabi marketing season 2021-22, the Cabinet Committee on Economic Affairs (CCEA) announced highest increase in Minimum Support Price (MSP) for _____.**

Ans
✘ 1. barley
✘ 2. wheat
✔ 3. lentil
✘ 4. gram

Dots Academy

Question ID : **65497842896**
Status : **Answered**
Chosen Option : **1**

Q.25 **Who among the following won the 'Crossword Book Award 2020' for a debut novel?**

Ans
✘ 1. Shals Mahajan
✘ 2. Twinkle Khanna
✘ 3. Siddhartha Sarma
✔ 4. Madhuri Vijay

Question ID : **65497843516**
Status : **Not Attempted and Marked For Review**
Chosen Option : **--**

Section : **Quantitative Aptitude**

Q.1 The base of a triangle is increased by 40%. By what percentage (correct to two decimal places) should its height be increased so that the area increases by 60%?

Ans
✘ 1. 20.01%
✘ 2. 15.54%
✔ 3. 14.29%
✘ 4. 18.62%

Question ID : **65497843125**
Status : **Not Attempted and Marked For Review**
Chosen Option : **--**

Q.2

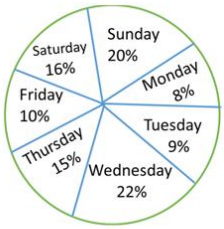

Study the given pie-chart and answer the question that follows.
The chart represents the percentage-wise distribution of total number of vanilla cakes and chocolate cakes sold every day in a week. Total number of cakes sold in a week = 10500.

The ratio of vanilla cakes sold to chocolate cakes sold on Friday is 4 : 3. If the selling price of one vanilla cake is ₹9 and that of one chocolate cake is ₹10, then the total amount earned (in ₹) by selling all the vanilla cakes and chocolate cakes on Friday is:

Ans
✗ 1. 8,900
✗ 2. 10,000
✗ 3. 11,000
✓ 4. 9,900

Dots Academy

Question ID : **65497842940**
Status : **Answered**
Chosen Option : **4**

Q.3 Let $x\ cm^2$ be the surface area and $y\ cm^3$ be the volume of a sphere such that $y = 14x$. What is the radius (in cm) of the sphere?

Ans
✗ 1. 68
✗ 2. 51
✗ 3. 102
✓ 4. 42

Question ID : **65497844665**
Status : **Not Attempted and Marked For Review**
Chosen Option : **--**

Q.4 Find the value of $(1.6)^3 - (0.9)^3 - (0.7)^3$.

Ans
✗ 1. −3.24
✗ 2. 3.24
✓ 3. 3.024
✗ 4. −3.024

Question ID : **65497843536**
Status : **Answered**
Chosen Option : **3**

Q.5 A, B and C start a business. A invests $33\frac{1}{3}\%$ of the total capital, B invests 25% of the remaining, and C invests the rest. If the total profit at the end of the year is ₹1,86,000, then A's share of the profit (in ₹) is:

Ans
✗ 1. 64,000
✓ 2. 62,000
✗ 3. 59,000
✗ 4. 61,000

Dots Academy

Question ID : **65497842723**
Status : **Answered**
Chosen Option : **2**

Q.6 The sides PQ and PR of ΔPQR are produced to points S and T, respectively. The bisectors of $\angle SQR$ and $\angle TRQ$ meet at point U. If $\angle QUR = 69°$, then the measure of $\angle P$ is:

Ans
✗ 1. $21°$
✗ 2. $31°$
✓ 3. $42°$
✗ 4. $69°$

Question ID : **65497842732**
Status : **Not Attempted and Marked For Review**
Chosen Option : **--**

Q.7 Person A can do one-fifth of the work in 3 days, while B's efficiency is half of that of A. In how many days A and B working together can do half of the work?

Ans
✓ 1. 5
✗ 2. 6
✗ 3. 7
✗ 4. 4

Question ID : **65497843533**
Status : **Answered**
Chosen Option : **2**

Q.8 Let $\Delta ABC \sim \Delta PQR$ and $\frac{ar(\Delta ABC)}{ar(\Delta QPR)} = \frac{64}{169}$. If AB = 10 cm, BC = 7 cm and AC = 16 cm, then PR (in cm) is equal to:

Ans
✗ 1. 15
✓ 2. 26
✗ 3. 13
✗ 4. 21

Question ID : **65497843541**
Status : **Not Attempted and Marked For Review**
Chosen Option : **--**

Q.9 If $x + y + z = 2$, $xy + yz + zx = -11$, and $xyz = -12$, then what is the value of $x^3 + y^3 + z^3$?

Ans

✗ 1. 36

✗ 2. 42

✓ 3. 38

✗ 4. 40

Question ID : **65497842729**
Status : **Not Attempted and Marked For Review**
Chosen Option : **--**

Q.10 What is the value of p, if $25(3 + 4p) \div 12$ of $5 - 3 \times 8 = 6$?

Ans

✓ 1. $17\frac{1}{4}$

✗ 2. 69

✗ 3. $15\frac{1}{3}$

✗ 4. 72

Dots Academy

Question ID : **65497842920**
Status : **Not Attempted and Marked For Review**
Chosen Option : **--**

Q.11 An isosceles ΔMNP is inscribed in a circle. If $MN = MP = 16\sqrt{5}$ cm, and $NP = 32$ cm, what is the radius (in cm) of the circle?

Ans

✗ 1. $18\sqrt{5}$

✓ 2. 20

✗ 3. $20\sqrt{5}$

✗ 4. 18

Question ID : **65497843135**
Status : **Not Attempted and Marked For Review**
Chosen Option : **--**

Q.12

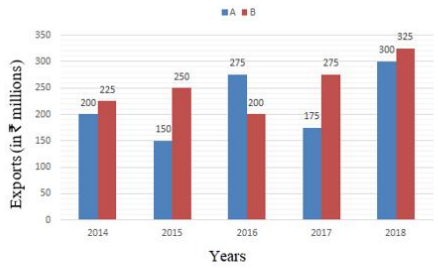

Study the given bar graph and answer the question that follows.

The bar graph shows the exports of cars of type A and B (in ₹ millions) from 2014 to 2018.

What is the ratio of the total exports of cars of type A in 2016 and 2018 to the total exports of cars of type B in 2015 and 2017?

Ans

✗ 1. 13 : 12

✗ 2. 10 : 9

✓ 3. 23 : 21

✗ 4. 5 : 4

Dots Academy

Question ID : **65497842436**
Status : **Answered**
Chosen Option : **1**

Q.13 If $sin^2\theta - cos^2\theta - 3sin\theta + 2 = 0$, $0° < \theta < 90°$, then what is the value of $1 + sec\theta + tan\theta$?

Ans

✗ 1. $-1 + \sqrt{3}$

✗ 2. $-1 - \sqrt{3}$

✗ 3. $1 - \sqrt{3}$

✓ 4. $1 + \sqrt{3}$

Question ID : **65497843543**
Status : **Answered**
Chosen Option : **4**

Q.14 A shopkeeper allows 28% discount on the marked price of an article and still makes a profit of 30%. If he gains ₹30.90 on the sale of one article, then what is the marked price (to the nearest ₹) of the article?

Ans

✗ 1. 194

✗ 2. 103

✓ 3. 186

✗ 4. 134

Question ID : **65497844134**
Status : **Answered**
Chosen Option : **3**

Q.15

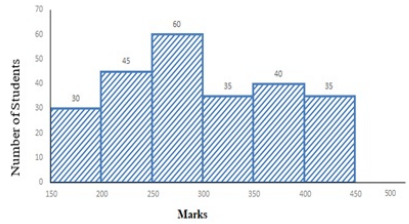

Study the given histogram that shows the marks obtained by students in an examination and answer the question that follows.

The number of students who obtained less than 200 marks is what percentage less than the number of students who obtained 400 or more marks (correct to one decimal place)?

Ans

✗ 1. 21.6%

✗ 2. 11.9%

✗ 3. 17.8%

✓ 4. 14.3%

Question ID : **65497844356**
Status : **Answered**
Chosen Option : **2**

Q.16

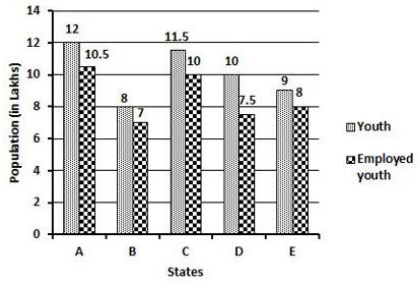

The following bar graph shows the total number of youth (in lakhs) and the number of employed youth (in lakhs) in 5 states A, B, C, D and E.
What is the percentage of employed youth in states A and E taken together?

Ans

✗ 1. $82\frac{8}{21}$

✓ 2. $88\frac{2}{21}$

✗ 3. $88\frac{1}{21}$

✗ 4. $88\frac{8}{21}$

Dots Academy

Question ID : **65497843747**
Status : **Answered**
Chosen Option : **2**

Q.17 What is the least number which when decreased by 7 is divisible by 15, 24, 28 and 32?

Ans
✗ 1. 10067
✓ 2. 10087
✗ 3. 10077
✗ 4. 10097

Question ID : **65497842919**
Status : **Not Attempted and Marked For Review**
Chosen Option : **--**

Q.18 The curved surface area of a right circular cylinder is 616 cm^2 and the area of its base is 38.5 cm^2. What is the volume (in cm^3) of the cylinder? (Take $\pi = \frac{22}{7}$)

Ans
✗ 1. 1243
✗ 2. 1155
✗ 3. 1408
✓ 4. 1078

Dots Academy

Question ID : **65497844346**
Status : **Not Answered**
Chosen Option : **--**

Q.19 The length of the shadow on the ground of a tall tree of height 45 m is $15\sqrt{3}$ m. What is the angle (in degrees) of elevation of the sun?

Ans
✗ 1. 45°
✗ 2. 90°
✓ 3. 60°
✗ 4. 30°

Question ID : **65497842938**
Status : **Not Answered**
Chosen Option : **--**

Q.20 A person travels $5x$ distance at a speed of 5 km/h, x distance at a speed of 5 km/h, and $4x$ distance at a speed of 6 km/h, and takes a total of 112 minutes. What is the total distance (in km) travelled by the person?

Ans
✗ 1. 12
✗ 2. 8
✗ 3. 9
✓ 4. 10

Question ID : **65497842726**
Status : **Not Answered**
Chosen Option : **--**

Q.21 A shopkeeper bought 40 pieces of an article at a rate of ₹50 per item. He sold 35 pieces with 20% profit. The remaining 5 pieces were found to be damaged and he sold them with 10% loss. Find his overall profit percentage.

Ans
✗ 1. 10%
✗ 2. 32.5%
✓ 3. 16.25%
✗ 4. 30%

Question ID : **65497843530**
Status : **Not Answered**
Chosen Option : **--**

Q.22 If the nine-digit number 9m2365n48 is completely divisible by 88, what is the value of $(m^2 \times n^2)$, for the smallest value of n, where m and n are natural numbers?

Ans
✗ 1. 36
✗ 2. 32
✗ 3. 20
✓ 4. 64

Question ID : **65497843120**
Status : **Not Answered**
Chosen Option : **--**

Q.23 If Seema invests ₹17,650 in an account that yields 8.5% p.a. simple interest, then how much (to nearest ₹) will she have after 5 years?

Ans
✗ 1. 25,115
✓ 2. 25,151
✗ 3. 21,551
✗ 4. 21,155

Dots Academy

Question ID : **65497844340**
Status : **Not Answered**
Chosen Option : **--**

Q.24 $(sec\emptyset - tan\emptyset)^2 (1 + sin\emptyset)^2 \div cos^2\emptyset = ?$

Ans
✗ 1. $cos^2\emptyset$
✓ 2. 1
✗ 3. $cot^2\emptyset$
✗ 4. -1

Question ID : **65497842734**
Status : **Not Answered**
Chosen Option : **--**

Q.25 The average of 46 numbers is 50.5. The average of the first 25 numbers is 45 and that of the last 18 numbers is 56. The 28th number is 67. If the 26th and 27th numbers are excluded, then what is the average of the remaining numbers?

Ans
✗ 1. 51.5
✓ 2. 50
✗ 3. 51
✗ 4. 50.4

Dots Academy

Question ID : **65497844667**
Status : **Not Answered**
Chosen Option : **--**

Section : **English Comprehension**

Q.1 Select the correct active voice form of the given sentence

A cartoon film is being watched by Praveen.

Ans
✗ 1. Praveen is watched a cartoon film.
✗ 2. Praveen had been watching a cartoon film.
✓ 3. Praveen is watching a cartoon film.
✗ 4. Praveen would like to watch a cartoon film.

Question ID : **65497842746**
Status : **Answered**
Chosen Option : **3**

Q.2 Given below are four jumbled sentences. Select the option that gives their correct order.

A. Finally, it can be termed as the channel for all trade, and what is more important, of all ideas.
B. It also provides framework to all economic development.
C. It is the road which determines the site of many cities and the growth and nourishment of all.
D. The road is one of the great fundamental institutions of mankind.

Ans
✗ 1. DBAC
✗ 2. CABD
✓ 3. DCBA
✗ 4. BDAC

Question ID : **65497842958**
Status : **Answered**
Chosen Option : **3**

Q.3 Select the option that can be used as a one-word substitute for the given group of words.

A tank for fish or water plants

Ans
✗ 1. Museum
✓ 2. Aquarium
✗ 3. Reservoir
✗ 4. Aviary

Question ID : **65497843572**
Status : **Answered**
Chosen Option : **2**

Q.4 **Select the option that expresses the given sentence in indirect speech.**

She said to her, "Will you ready my suit tomorrow?"

Ans
✔ 1. She asked her if she would ready her suit the next day.
✘ 2. She asked her if she would ready her suit tomorrow.
✘ 3. She asked her that if she would ready her suit tomorrow
✘ 4. She said her if she would ready her suit tomorrow.

Question ID : **65497844369**
Status : **Answered**
Chosen Option : **1**

Q.5 **Select the most appropriate synonym of the given word.**

Eventually

Ans
✘ 1. Initially
✘ 2. Primarily
✘ 3. Originally
✔ 4. Ultimately

Question ID : **65497842758**
Status : **Answered**
Chosen Option : **4**

Q.6 **Select the option that can be used as a one-word substitute for the given group of words.**

An image of a God used for worship

Ans
✔ 1. Idol
✘ 2. Model
✘ 3. Temple
✘ 4. Icon

Dots Academy

Question ID : **65497842763**
Status : **Answered**
Chosen Option : **1**

Q.7 **Select the most appropriate meaning of the following idiom.**

Nip in the bud

Ans
✘ 1. To destroy late
✘ 2. To cut the buds
✔ 3. To destroy early
✘ 4. Not to destroy

Question ID : **65497844378**
Status : **Answered**
Chosen Option : **3**

Q.8 **The following sentence has been split into four segments. Identify the segment that contains a grammatical error.**

Athens was / a most luminous / of all city-states / of ancient Greece.

Ans
✔ 1. a most luminous
✘ 2. of all city-states
✘ 3. Athens was
✘ 4. of ancient Greece

Question ID : **65497842540**
Status : **Answered**
Chosen Option : **2**

Q.9 **Select the most appropriate ANTONYM of the given word.**

CENTRE

Ans
✘ 1. Definite
✘ 2. Mainstream
✘ 3. Clear
✔ 4. Periphery

Dots Academy

Question ID : **65497844376**
Status : **Answered**
Chosen Option : **4**

Q.10 **Select the most appropriate option to fill in the blank.**

Now after the COVID-19 situation has _____, Bangladesh has started air travel services for other countries including India.

Ans
✘ 1. enriched
✘ 2. advanced
✘ 3. progressed
✔ 4. improved

Question ID : **65497843574**
Status : **Answered**
Chosen Option : **3**

Q.11 **Select the INCORRECTLY spelt word.**

Ans
✔ 1. Wellfare
✘ 2. Deceive
✘ 3. Believe
✘ 4. Leisure

Question ID : **65497842765**
Status : **Answered**
Chosen Option : **1**

Q.12 **Select the option that will improve the underlined part of the given sentence. In case no improvement is needed, select 'No improvement required'.**

You are welcome <u>to partake</u> this light refreshment.

Ans
- ✗ 1. No improvement required
- ✗ 2. in partaken
- ✓ 3. to partake of
- ✗ 4. for partaking

Question ID : **65497842957**
Status : **Answered**
Chosen Option : **4**

Q.13 **Select the most appropriate ANTONYM of the given word.**

Ransack

Ans
- ✗ 1. Pilfer
- ✗ 2. Seize
- ✓ 3. Protect
- ✗ 4. Raid

Dots Academy

Question ID : **65497843163**
Status : **Not Attempted and Marked For Review**
Chosen Option : **--**

Q.14 **Select the option that expresses the given sentence in passive voice.**

They catch whale sharks commercially in some places around the world.

Ans
- ✗ 1. Whale sharks are being caught commercially in some places around the world.
- ✗ 2. Whale sharks were caught commercially in some places around the world.
- ✗ 3. Whale sharks have been caught commercially in some places around the world.
- ✓ 4. Whale sharks are caught commercially in some places around the world.

Question ID : **65497842947**
Status : **Answered**
Chosen Option : **1**

Q.15 **The following sentence has been split into four segments. Identify the segment that contains a grammatical error.**

We thought / there was a good idea / to wear snow boots / before we stepped out.

Ans
- ✗ 1. before we stepped out
- ✗ 2. We thought
- ✓ 3. there was a good idea
- ✗ 4. to wear snow boots

Question ID : **65497842743**
Status : **Answered**
Chosen Option : **2**

Q.16 **Select the most appropriate option that can substitute the underlined segment in the given sentence. If there is no need to substitute it, select 'No substitution required'.**

None of the boys was willing to admit that he was in the wrong.

Ans
1. ready to admitting
2. admit
3. willing to admitting
4. No substitution required

Question ID : **65497843158**
Status : **Answered**
Chosen Option : **4**

Q.17 **Select the option that gives the most appropriate meaning of the underlined idiom.**

You have put me in a tight corner by telling me to keep quiet.

Ans
1. A secret place
2. A difficult situation
3. A comfortable situation
4. An embarrassing situation

Dots Academy

Question ID : **65497843165**
Status : **Answered**
Chosen Option : **2**

Q.18 **The following sentence has been divided into parts. One of them may contain an error. Select the part that contains the error from the given options. If you don't find any error, mark 'No error' as your answer.**

We ordered a Pizza / which are one of / my favourite foods.

Ans
1. No error
2. We ordered a Pizza
3. my favourite foods
4. which are one of

Question ID : **65497844360**
Status : **Answered**
Chosen Option : **4**

Q.19 **Select the most appropriate option that can substitute the underlined segment in the given sentence. If there is no need to substitute it, select 'No substitution required'.**

When Sirisha knock at the door someone peeped through the window.

Ans
1. No substitution required
2. knocked door
3. knocked at the door
4. knocked on door

Question ID : **65497844155**
Status : **Answered**
Chosen Option : **4**

Q.20 Select the most appropriate synonym of the given word.

Trendy

Ans
✗ 1. Familiar
✗ 2. Foreign
✓ 3. Popular
✗ 4. Common

Dots Academy

Question ID : **65497842959**
Status : **Answered**
Chosen Option : **3**

Comprehension:

In the following passage, some words have been deleted. Read the passage carefully and select the most appropriate option to fill in each blank.

There is always something so fascinating about trains and journeys. There (1) _____ certain symbols and signages inside and outside of the train. The (2) _____ of most of them might not be known to everyone. (3) _____ you are a frequent traveller or not, you may have (4) _____ the letter X or a cross mark on the back of the last (5) _____ of the train.

SubQuestion No : 21

Q.21 Select the most appropriate option to fill in blank number 1.

Ans
✗ 1. had been
✓ 2. are
✗ 3. were
✗ 4. will be

Question ID : **65497843556**
Status : **Answered**
Chosen Option : **2**

Comprehension:

In the following passage, some words have been deleted. Read the passage carefully and select the most appropriate option to fill in each blank.

There is always something so fascinating about trains and journeys. There (1) _____ certain symbols and signages inside and outside of the train. The (2) _____ of most of them might not be known to everyone. (3) _____ you are a frequent traveller or not, you may have (4) _____ the letter X or a cross mark on the back of the last (5) _____ of the train.

SubQuestion No : 22

Q.22 Select the most appropriate option to fill in blank number 2.

Ans
✗ 1. charge
✗ 2. senses
✓ 3. meanings
✗ 4. worth

Question ID : **65497843557**
Status : **Answered**
Chosen Option : **3**

Comprehension:

In the following passage, some words have been deleted. Read the passage carefully and select the most appropriate option to fill in each blank.

There is always something so fascinating about trains and journeys. There (1) _____ certain symbols and signages inside and outside of the train. The (2) _____ of most of them might not be known to everyone. (3) _____ you are a frequent traveller or not, you may have (4) _____ the letter X or a cross mark on the back of the last (5) _____ of the train.

SubQuestion No : 23

Q.23 Select the most appropriate option to fill in blank number 3.

Ans

✔ 1. Whether

✘ 2. Whichever

✘ 3. Whatever

✘ 4. However

Dots Academy

Question ID : **65497843558**
Status : **Answered**
Chosen Option : **1**

Comprehension:

In the following passage, some words have been deleted. Read the passage carefully and select the most appropriate option to fill in each blank.

There is always something so fascinating about trains and journeys. There (1) _____ certain symbols and signages inside and outside of the train. The (2) _____ of most of them might not be known to everyone. (3) _____ you are a frequent traveller or not, you may have (4) _____ the letter X or a cross mark on the back of the last (5) _____ of the train.

SubQuestion No : 24

Q.24 Select the most appropriate option to fill in blank number 4.

Ans

✘ 1. distinguished

✘ 2. known

✘ 3. recognised

✔ 4. noticed

Question ID : **65497843559**
Status : **Answered**
Chosen Option : **4**

Comprehension:

In the following passage, some words have been deleted. Read the passage carefully and select the most appropriate option to fill in each blank.

There is always something so fascinating about trains and journeys. There (1) _____ certain symbols and signages inside and outside of the train. The (2) _____ of most of them might not be known to everyone. (3) _____ you are a frequent traveller or not, you may have (4) _____ the letter X or a cross mark on the back of the last (5) _____ of the train.

SubQuestion No : 25

Q.25 Select the most appropriate option to fill in blank number 5.

Ans

✗ 1. bus

✗ 2. rail

✓ 3. coach

✗ 4. booth

Question ID : **65497843560**
Status : **Answered**
Chosen Option : **3**